Graphing equations

This task is about constructing a graph for a linear equation.

Draw the graph for each of these equations on to the axes provided.

a)

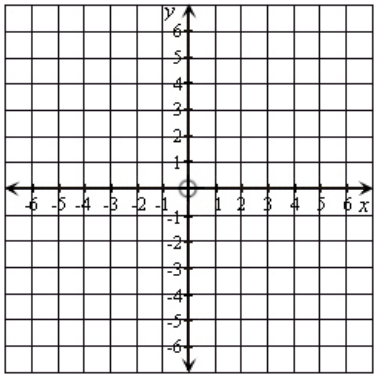

$y = 3x + 3$

b)

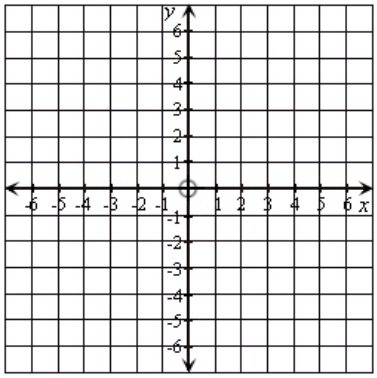

$y = \frac{2}{3}x - 3$

c)

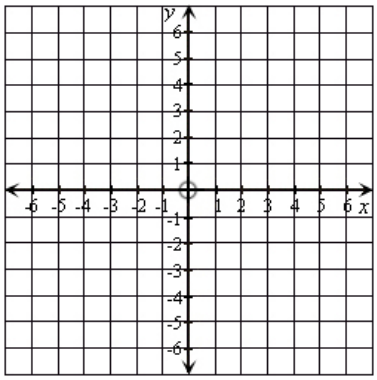

$y = {}^{-}x + 3$

Published on *Assessment Resource Banks* (https://arbs.nzcer.org.nz)