Missing parts

This task is about completing shape patterns.

Draw the missing shapes in each of these patterns.

a)

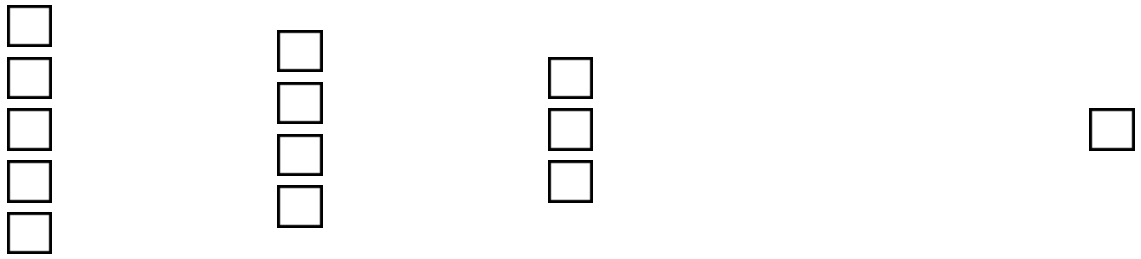

b)

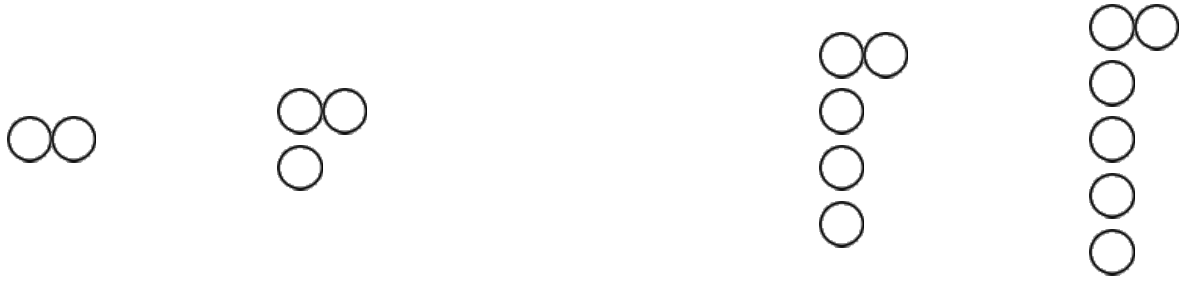

c)

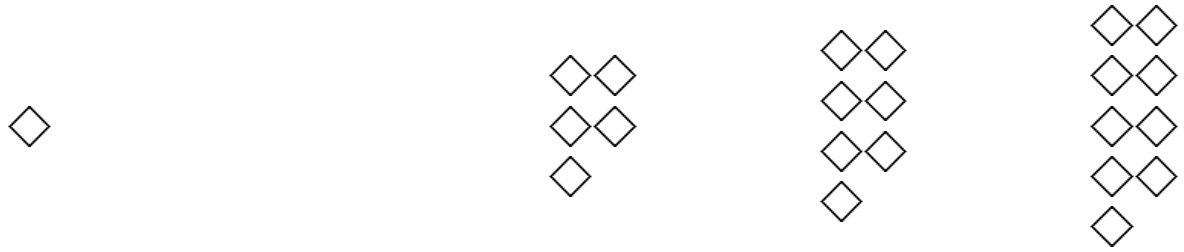

d)

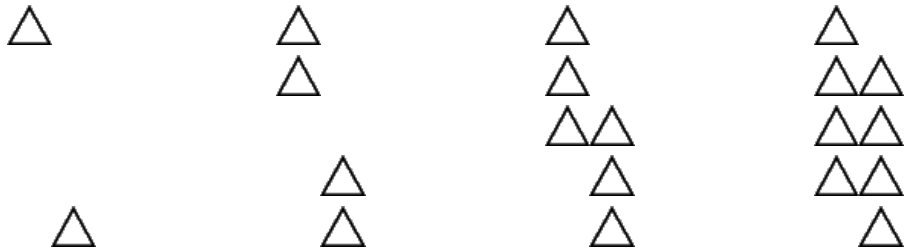

Published on https://newzealandcurriculum.tahurangi.education.govt.nz