Tiling rooms of a house

This task is about working out areas of rooms.

The tile is one unit of area. 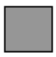

How many tiles would be needed to cover the area of each of the rooms?

a) 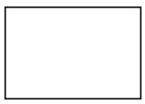

Bedroom _____

b) 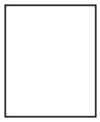

Bathroom _____

c) 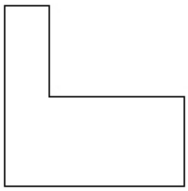

Kitchen _____

d) 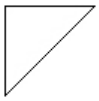

Porch _____

e)

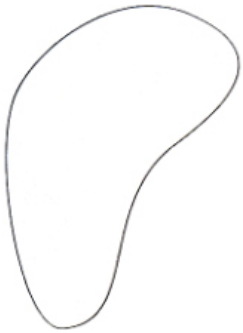

Guess the number of tiles needed to cover the shape. _____

Look at the tile to make a rough estimate of the number of tiles needed to cover the shape. _____

Published on *Assessment Resource Banks* (https://arbs.nzcer.org.nz)