Corners and sides II

This task is about shapes.

Shapes have corners and sides.

a)

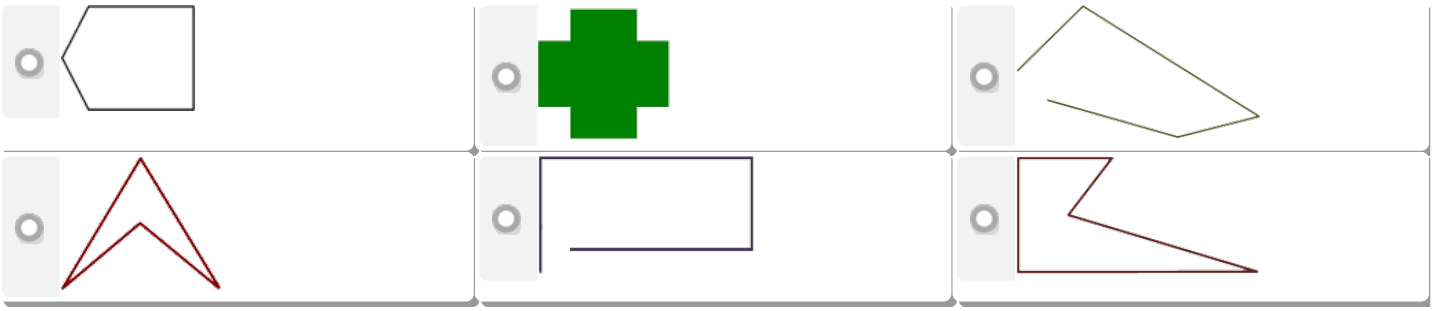

Choose all the shapes that have **exactly 4 sides.**

b)

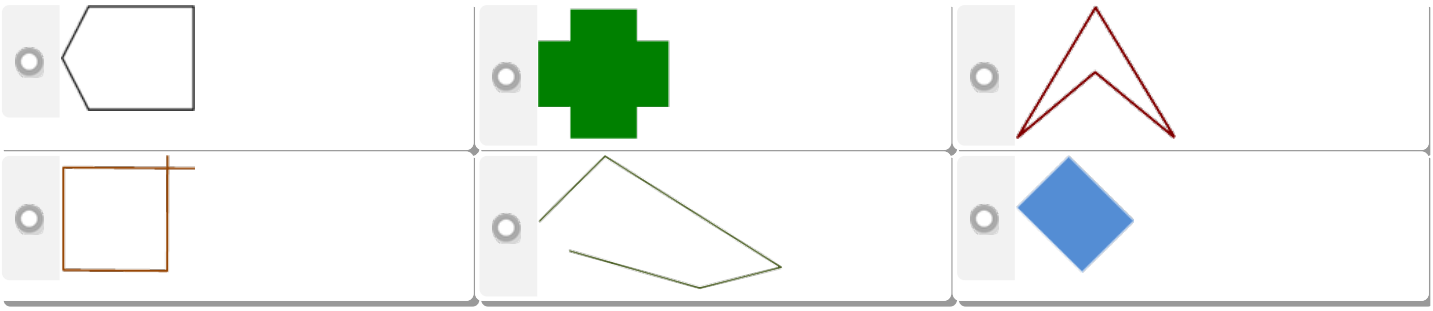

Choose all the shapes that have **exactly 4 corners.**

c)

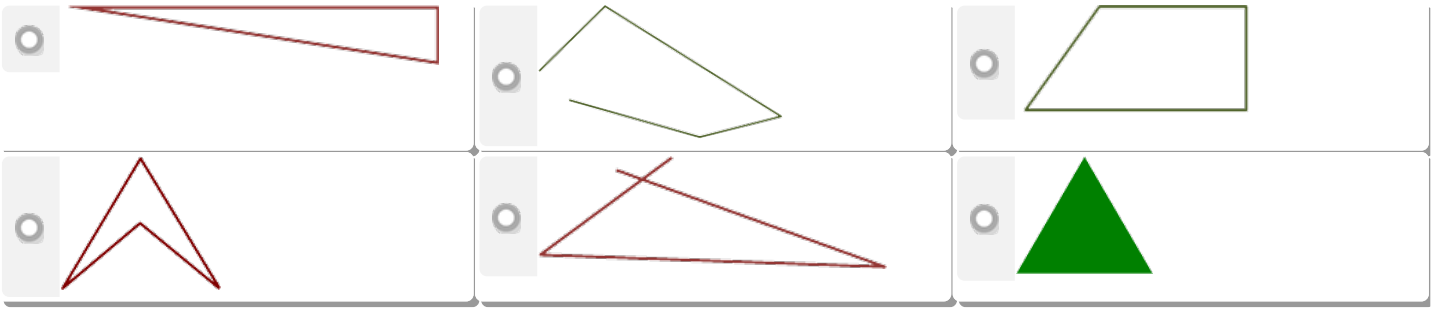

Choose all the shapes that have **exactly 3 corners.**

d)

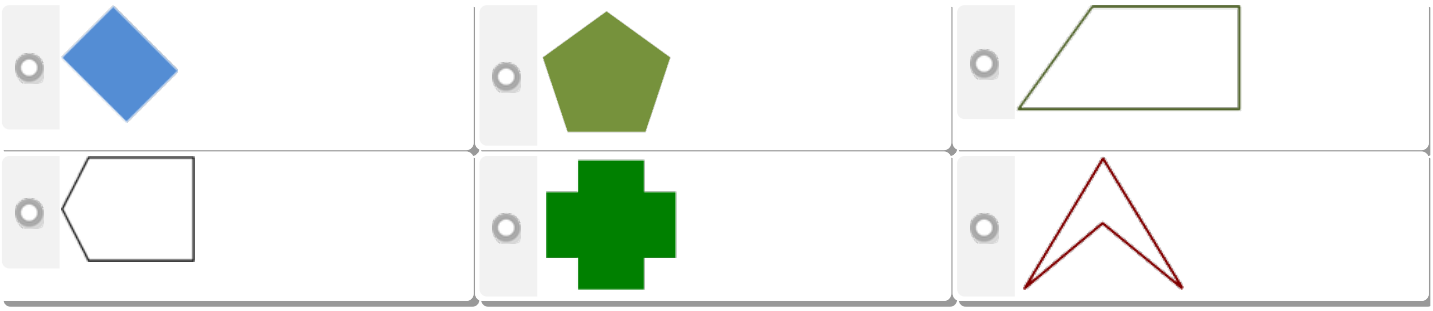

Choose all the shapes that have **more than 4 sides.**

Published on *Assessment Resource Banks* (https://arbs.nzcer.org.nz)