Ice in water

This task is about flotation.

a)

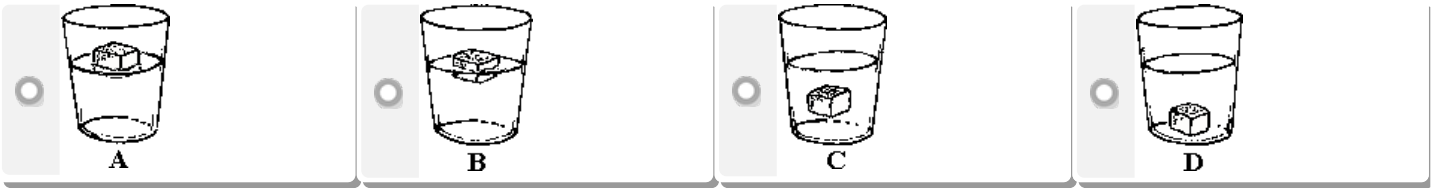

Which diagram correctly shows what happens to an ice cube when it is put in a glass of water?

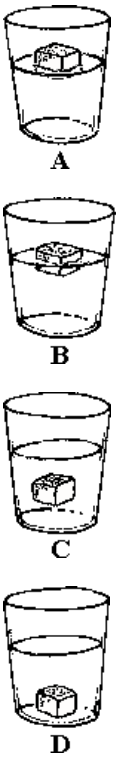

Your answer was:

b) The answer you chose is correct because ...

- cold things sink in warm water
- cold things float in warm water
- ice is lighter than water
- ice is heavier than water

Published on *Assessment Resource Banks* (https://arbs.nzcer.org.nz)