Waterfalls

This task is about erosion over time.

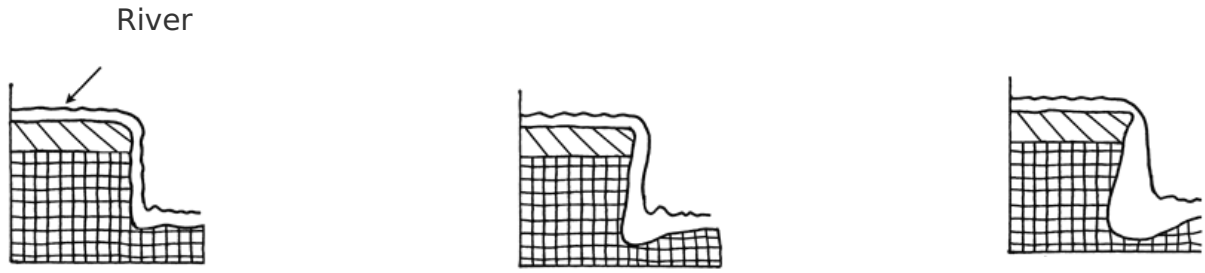

The sequence A shows the erosion at a waterfall over a period of time.

Sequence A

1 **2** **3**

Complete the two diagrams in each of Sequence B and C showing the erosion of these waterfalls over a similar length of time as sequence A.

Key: Soft rock Hard rock

Sequence B

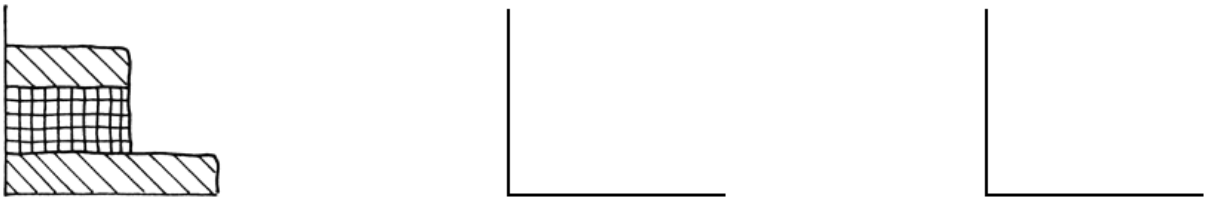

1 **2** **3**

Sequence C

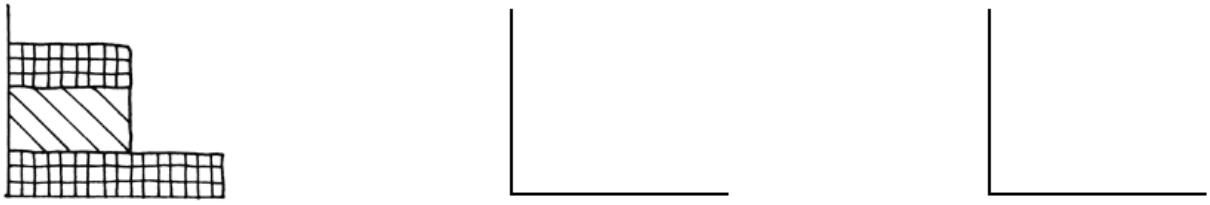

1 **2** **3**

Published on *Assessment Resource Banks* (https://arbs.nzcer.org.nz)