New Zealand rainfall

This task is about reading a climate map and creating a graph.

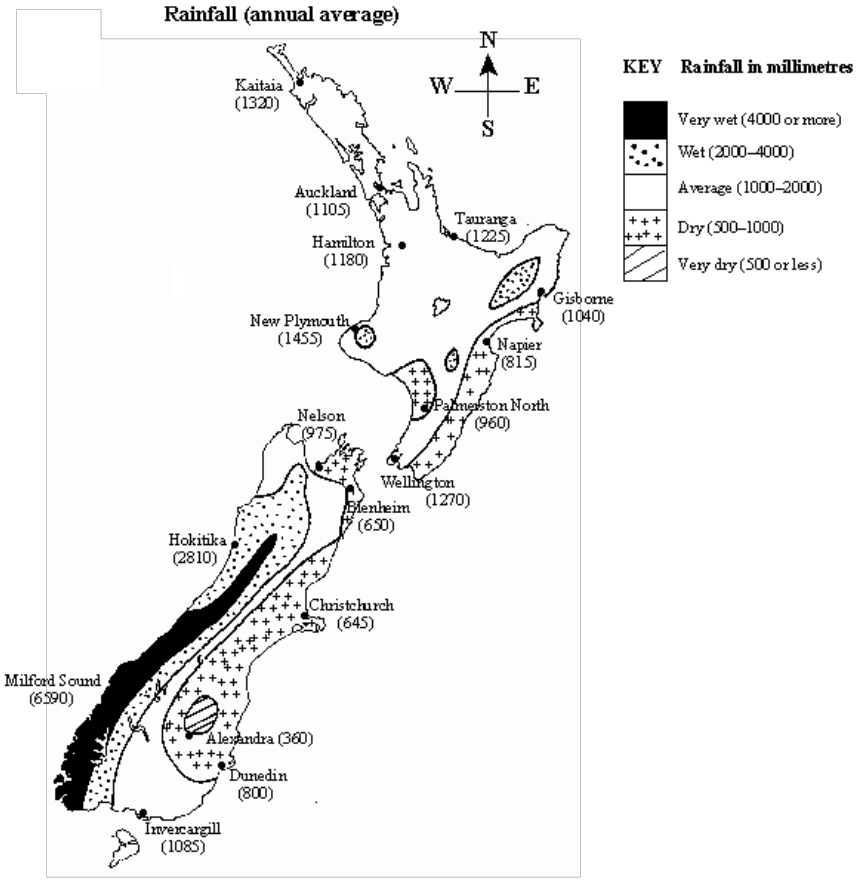

a) Which of the named places receives the most rainfall in the

i) North Island? _____

ii) South Island? _____

b) Write a statement which compares rainfall on the West Coast of the South Island, with rainfall on the East Coast of the South Island.

_____

_____

c) From the key, what description is given for the annual average rainfall in millimetres for the area in which you live?

(A) Very wet
(B) Wet
(C) Average
(D) Dry
(E) Very dry

d)

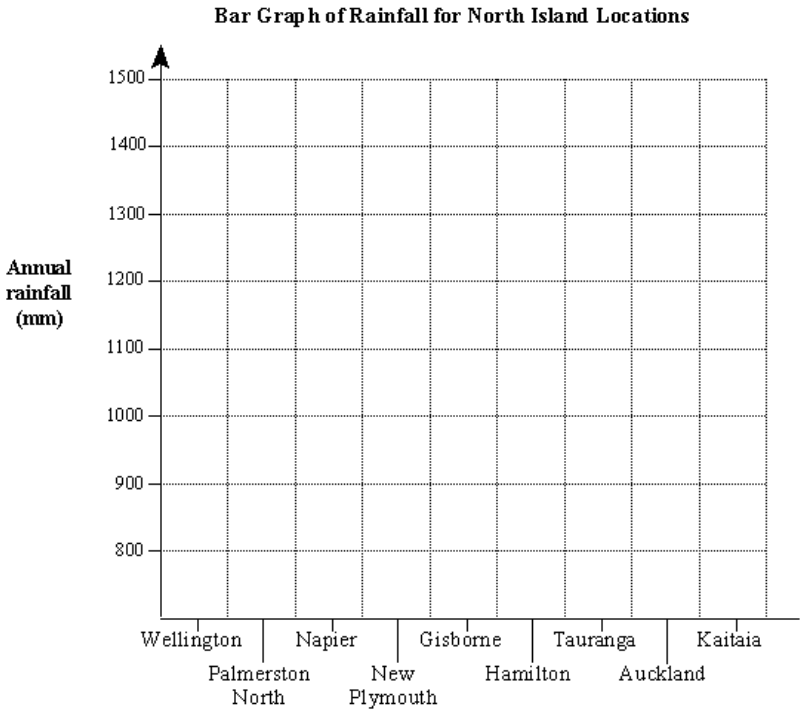

Complete this bar graph for the annual rainfall of the North Island places marked on the map.

Published on *Assessment Resource Banks* (https://arbs.nzcer.org.nz)