Matching nets and shapes

This task is about working out what shape is made from a net.

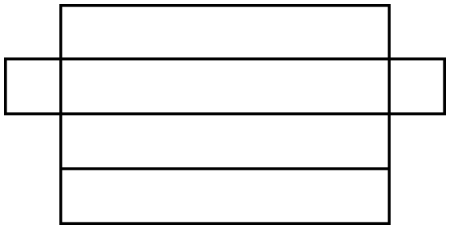

This is a net pattern

Select the shape below that shows what the net pattern will look like when it is folded up.

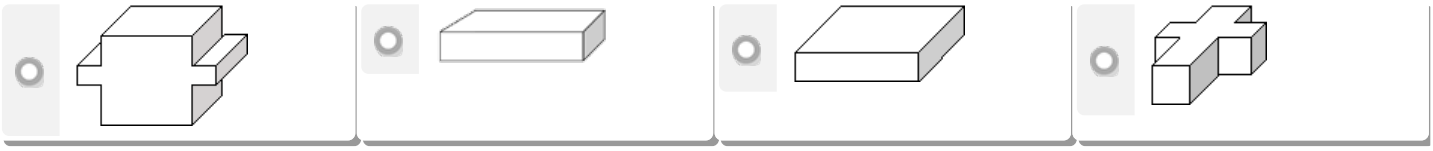

This is a net pattern

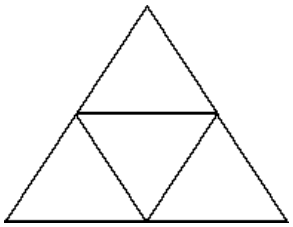

Select the shape below that shows what the net pattern will look like when it is folded up.

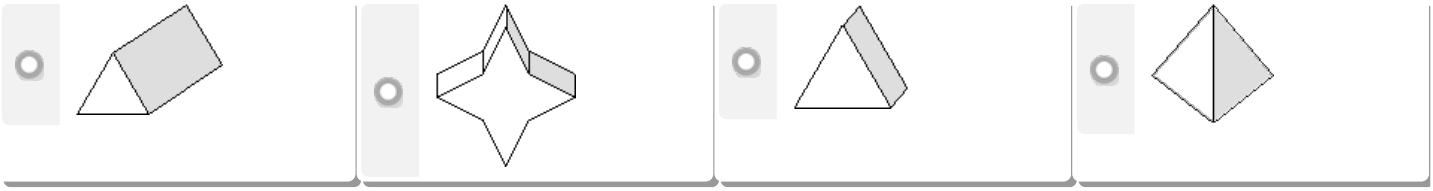

Published on *Assessment Resource Banks* (https://arbs.nzcer.org.nz)