Which is which?

This task is about diagrams that represent elements, compounds or mixtures.

Each of the diagrams can be labelled as being an element, compound or mixture.
Select the correct label for each diagram.

a) 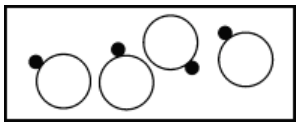

element | compound | mixture

b) 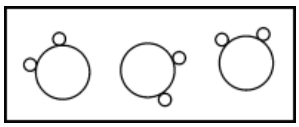

element | compound | mixture

c) 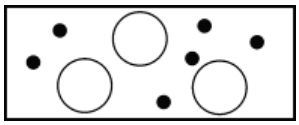

element | compound | mixture

d) 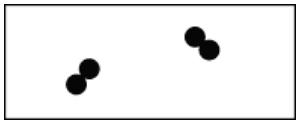

element | compound | mixture

e) 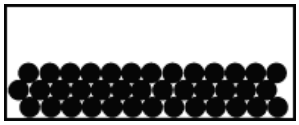

element | compound | mixture

f) 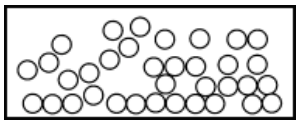

element | compound | mixture

g) 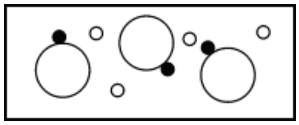

element | compound | mixture

h) 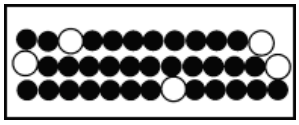

element | compound | mixture

Published on *Assessment Resource Banks* (https://arbs.nzcer.org.nz)