Producers, herbivores and carnivores

This task is about identifying producers, herbivores, and carnivores and explaining these terms.

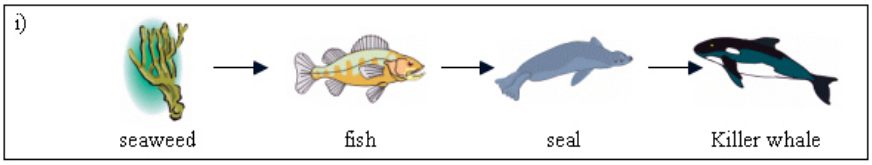

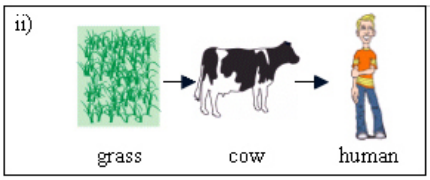

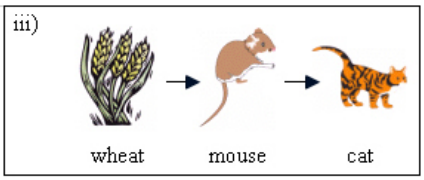

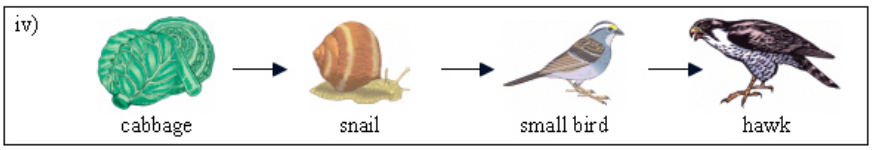

a) For the food chains above identify all the producers, the herbivores, and the carnivores.

Producers:

_____

Herbivores:

_____

Carnivores:

_____

b) i) Explain what a producer is

_____

_____

ii) Explain what a herbivore is

_____

_____

iii) Explain what a carnivore is

_____

_____

c) What does the arrow (⟶) mean in these food chains?

_____

Published on *Assessment Resource Banks* (https://arbs.nzcer.org.nz)