Spreading seeds 2

This task is about seed dispersal.

Finish the chart below by completing i) to iv) on how the seed is spread.

Name of plant	Drawing of seed	Explain how the seed is spread
i) Dandelion	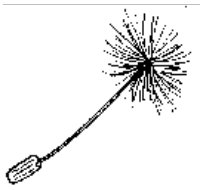	
ii) Hookgrass	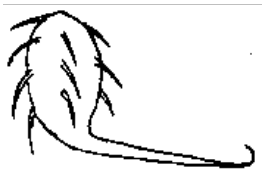	
iii) Strawberry	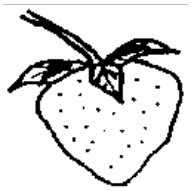	
iv) Sycamore tree	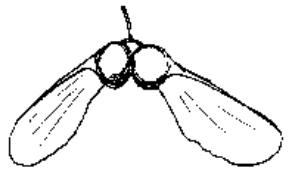	

Published on *Assessment Resource Banks* (https://arbs.nzcer.org.nz)