Measuring toy cars

This task is about how to use a ruler to measure length in centimetres.

Three children measured some toy cars.

They used the ruler under each car to measure its length.

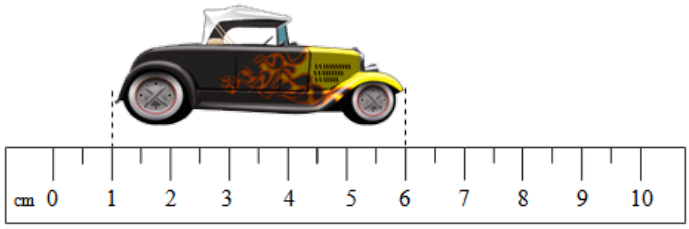

How long is the car above? _____ cm

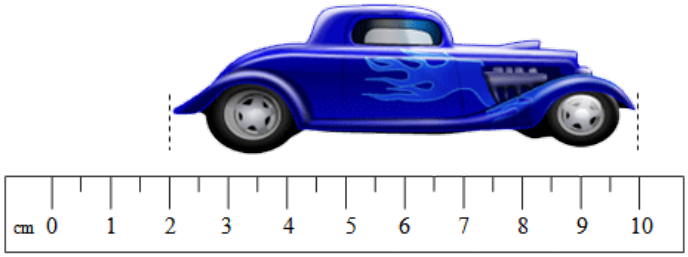

How long is the car above? _____ cm

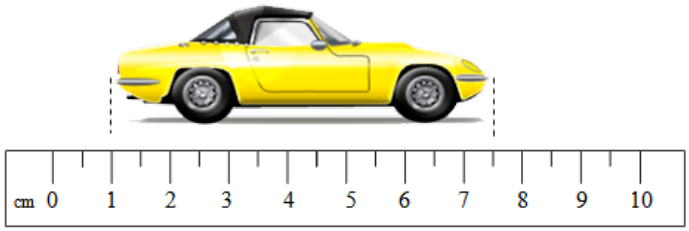

How long is the car above? _____ cm

Published on *Assessment Resource Banks* (https://arbs.nzcer.org.nz)