Identifying fish and shellfish

This task is about using a classification key to identify animals.

a)

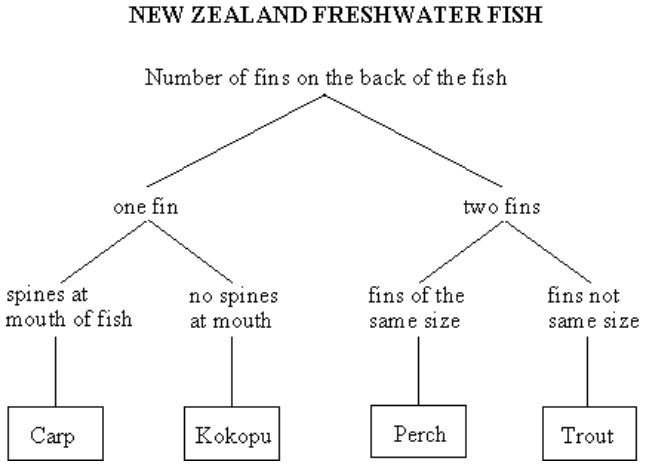

Use the chart above to identify this fish.

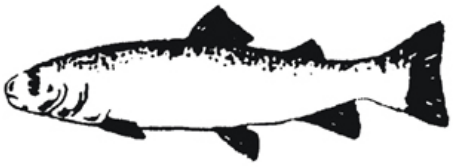

The fish shown is a ...

(**A**) trout.
(**B**) kōkopu.
(**C**) perch.
(**D**) carp.

b)

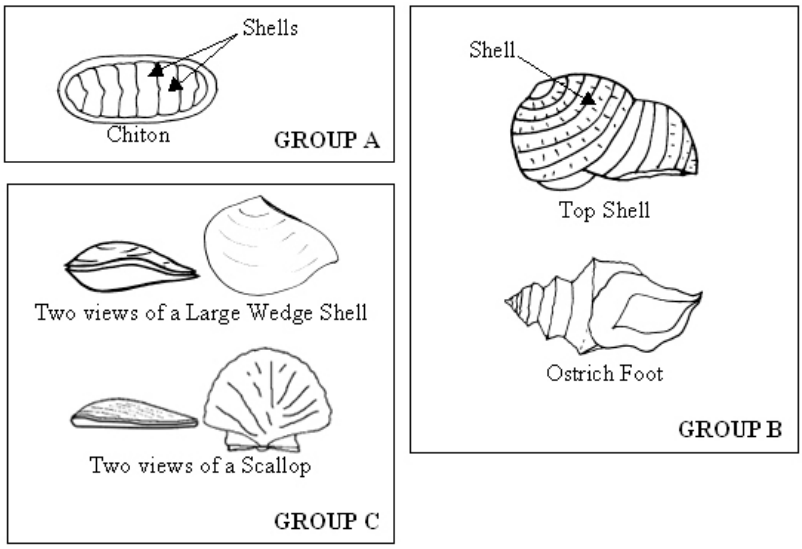

[NOT DRAWN TO SCALE]

These molluscs belong to three different groups: A, B, and C.

i) What feature do all these animals have in common? _____

ii)

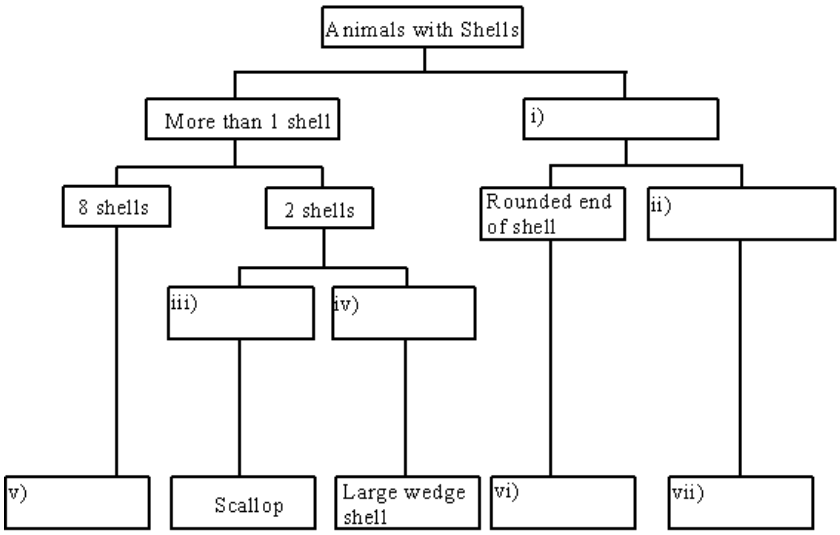

Complete the spaces i) to vii) so that someone would be able to identify these five animals.

Published on *Assessment Resource Banks* (https://arbs.nzcer.org.nz)