Toy car collections

This task is about comparing information on two graphs.

Ethan wanted to find an answer to his question.

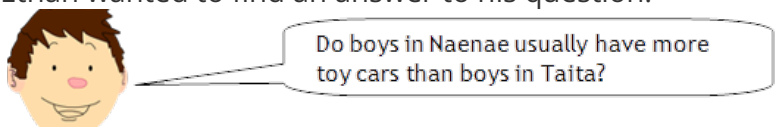

He drew two graphs with the data he collected.

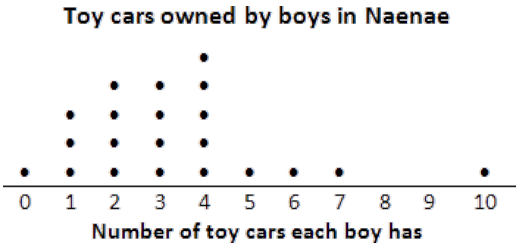

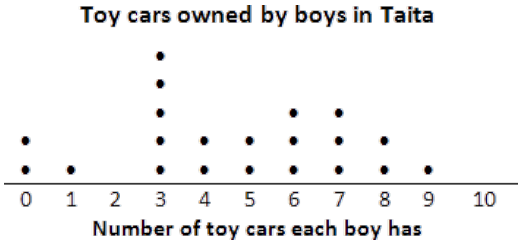

Which of these statements **best** describes these two graphs?
(select one)

- ○ Boys in Naenae usually own more toy cars than boys in Taita.
- ○ Boys in Naenae usually own fewer toy cars than boys in Taita.
- ○ Boys in Naenae own about the same number of toy cars as boys in Taita.
- ○ Boys in Naenae own 4 toy cars each.

Explain why you chose your answer

Published on *Assessment Resource Banks* (https://arbs.nzcer.org.nz)