View from a different angle

This task is about recognising a 3-D shape from different angles.

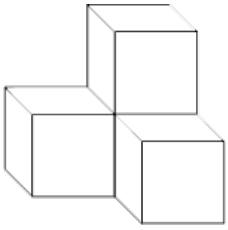

Jarrod had four cubes that were glued together. The shape is shown above.

Select all **the** shapes below which show Jarrod's shape from a different angle.
The shape may have been turned sideways or upside down, or rotated.

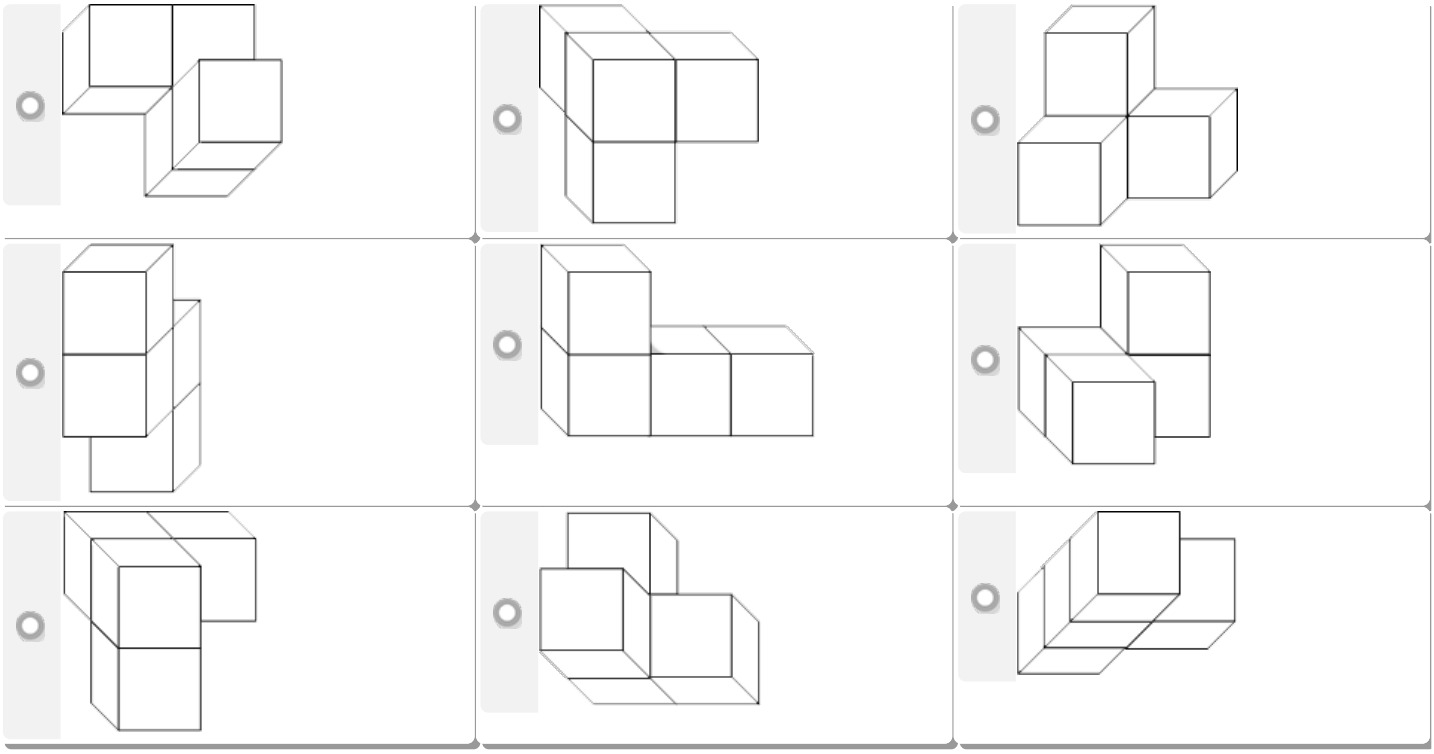

Published on https://newzealandcurriculum.tahurangi.education.govt.nz